Faccio qualche addizione in riga...

12 + 8 = ...

9 + 21 = ...

7 + 9 = ...

18 + 4 = ...

24 + 3 = ...

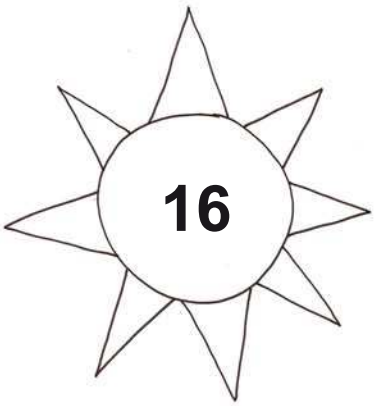

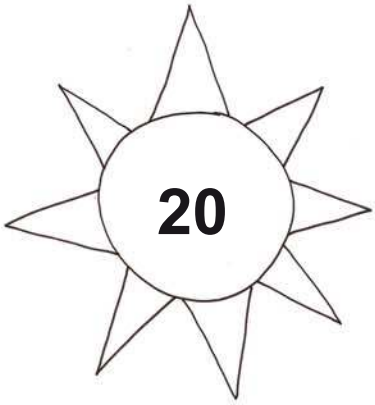

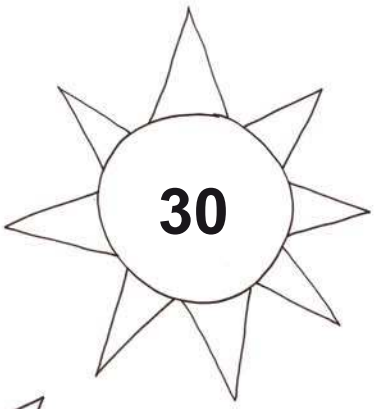

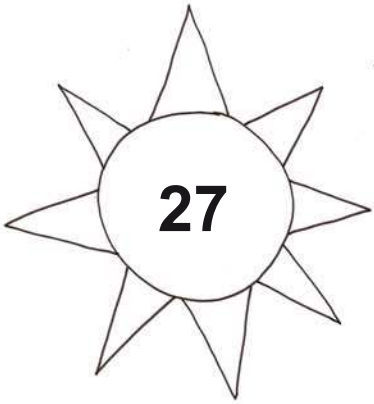

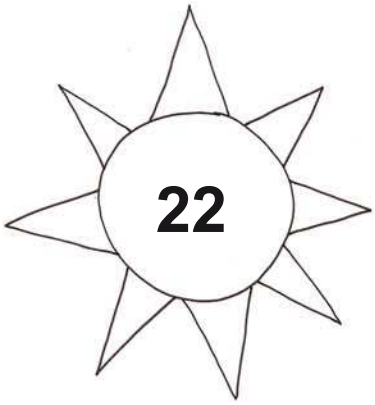

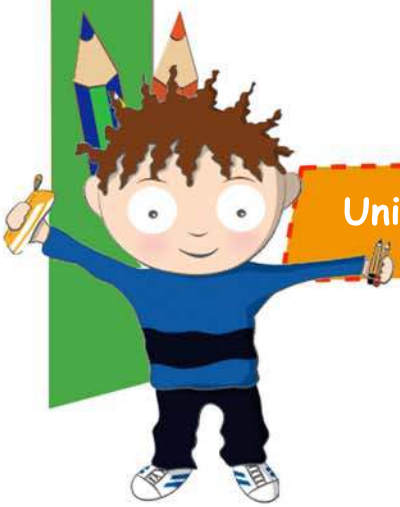

Unisci ogni addizioni al suo risultato e scrivilo.

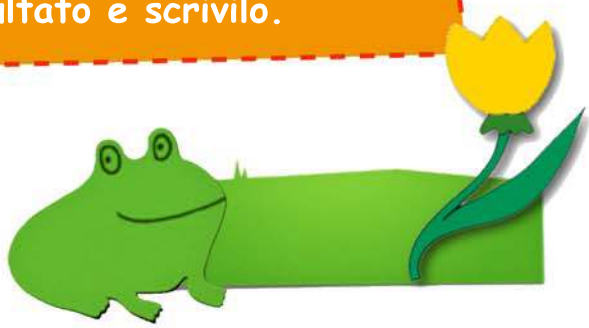