Scuola dell'Infanzia / Livello 3
Prima elementare

Contare da 1 a 7

Conta le forme su ogni domino e scrivi il numero corrispondente ad ognuno.

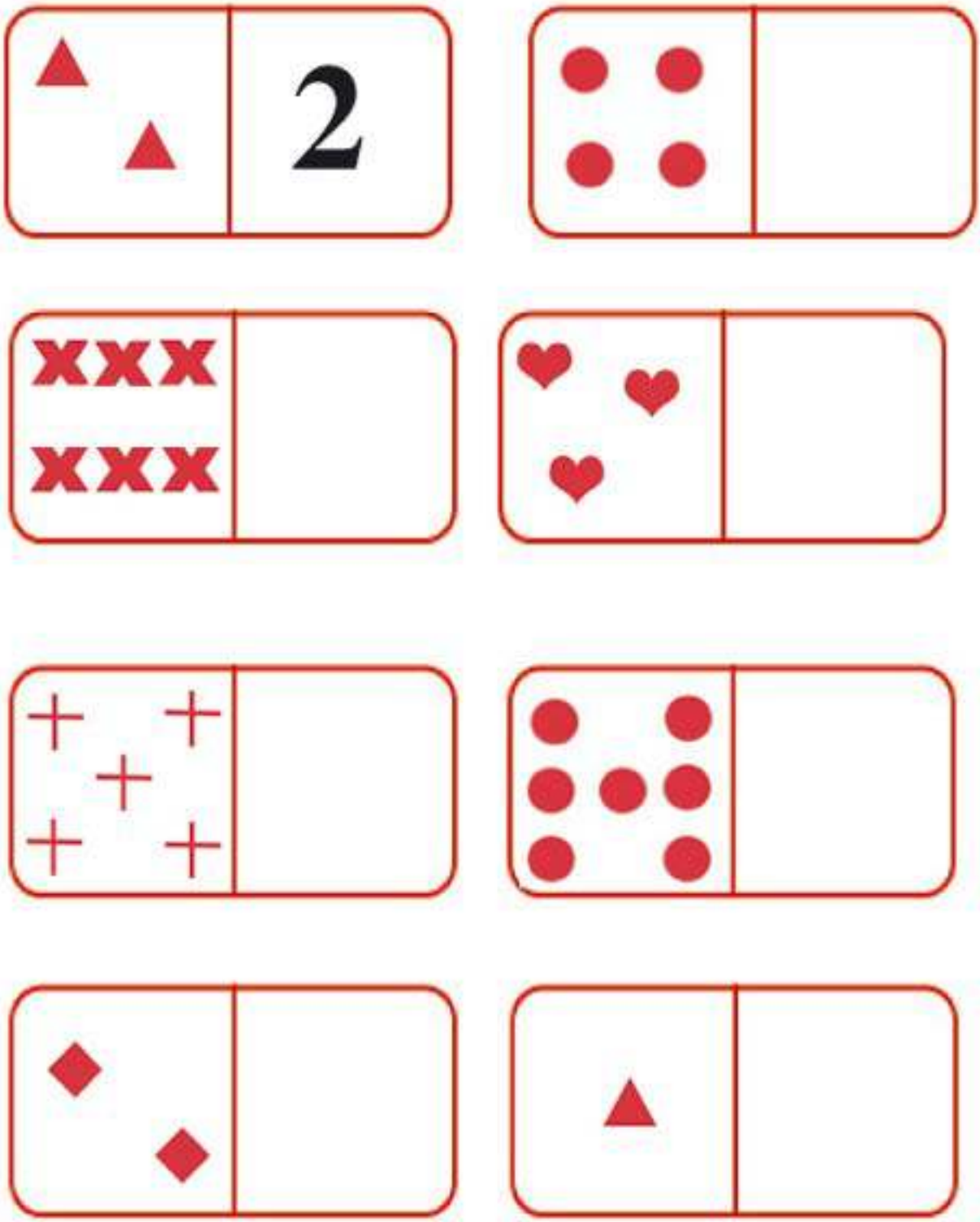

Sei soddisfatto

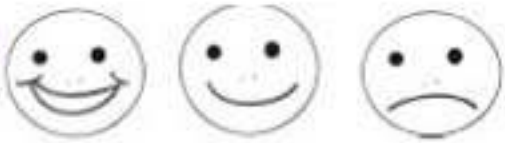

del tuo lavoro?

Cose per Crescere