Prima/seconda elementare

Addizioni da 5 a 10

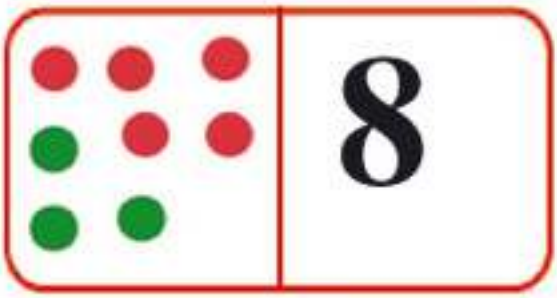

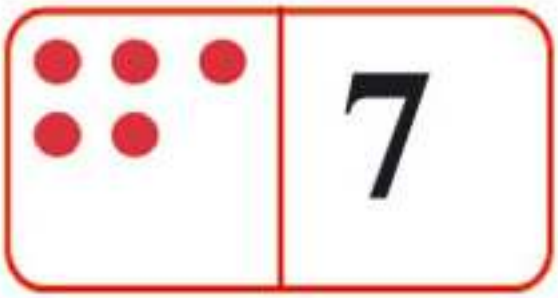

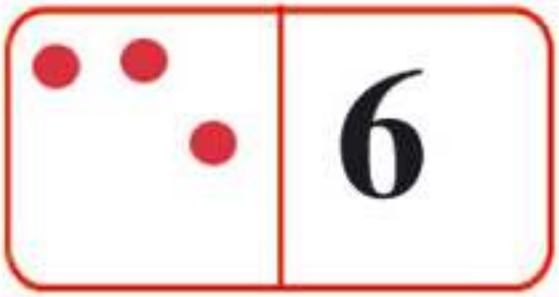

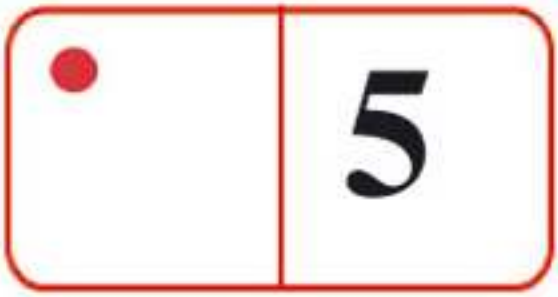

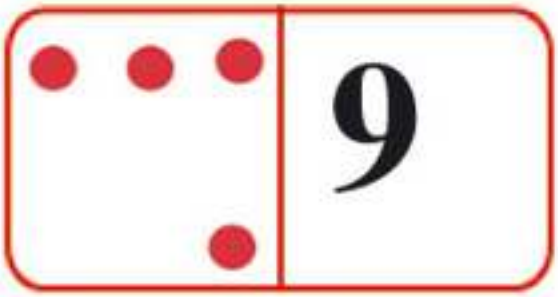

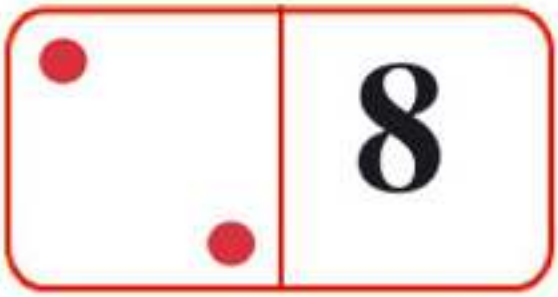

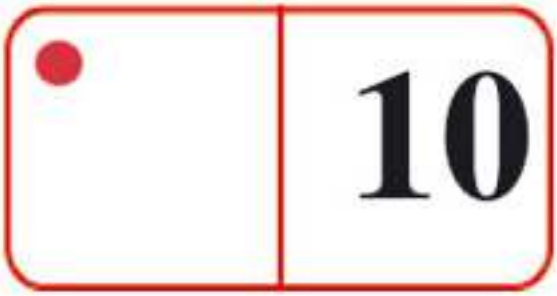

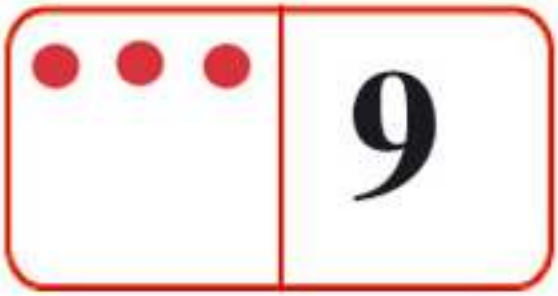

Conta i puntini su ogni domino e aggiungi i puntini mancanti per ottenere il numero giusto.

Sono 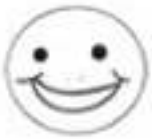 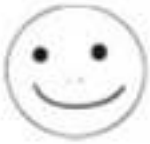 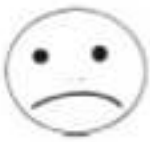 del mio lavoro

Cose per Crescere